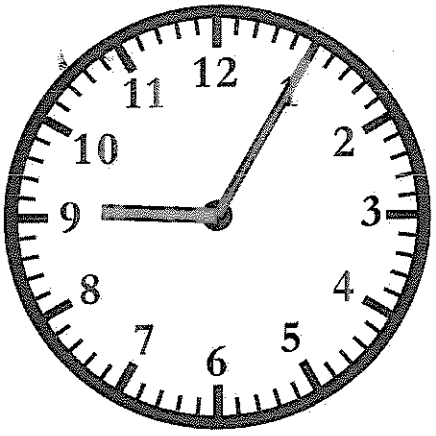

9h05

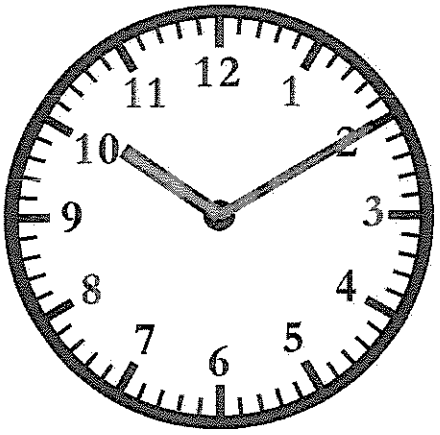

10h10

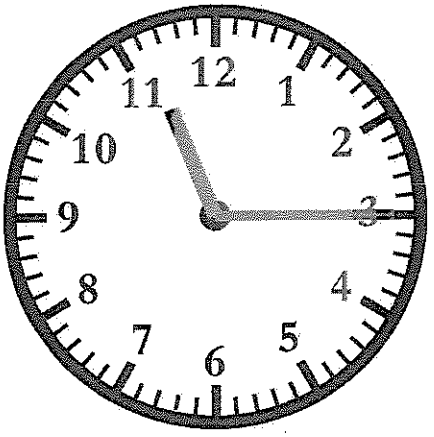

11h15

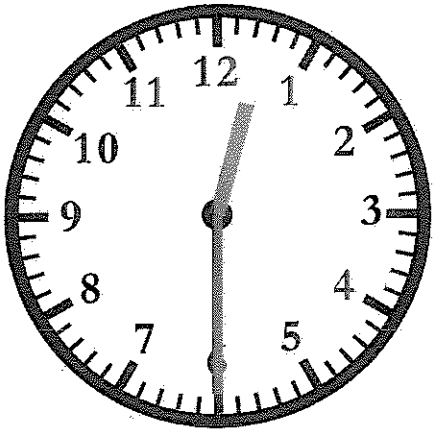

12h30

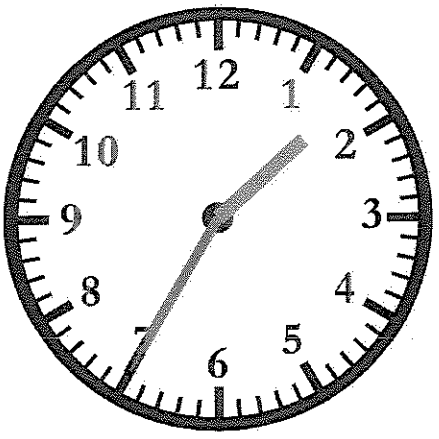

1h35

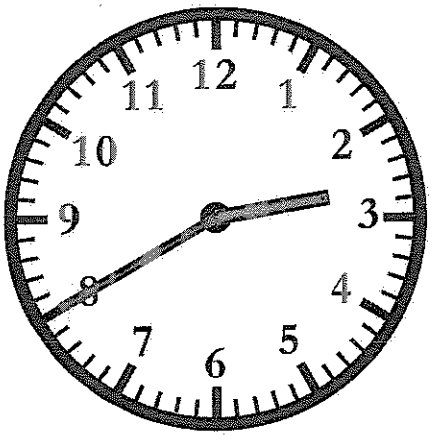

2h40

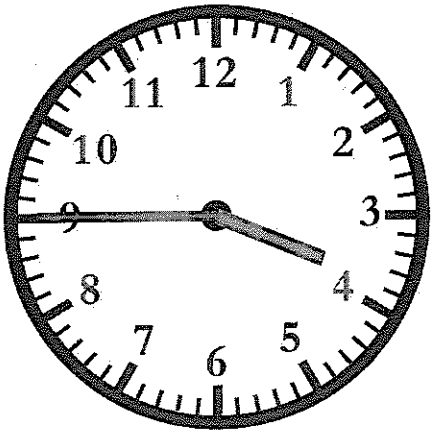

3h45

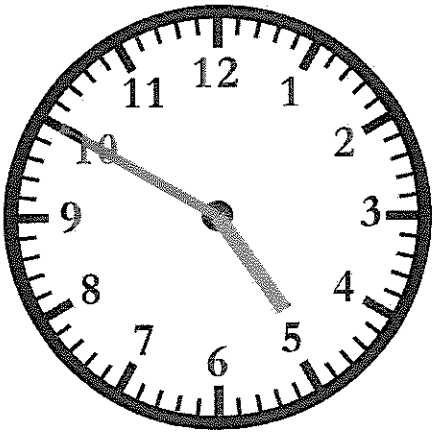

4h50

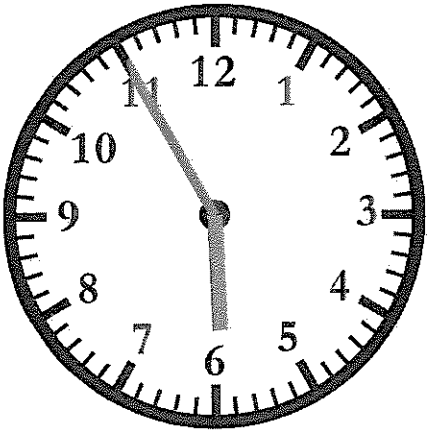

5h55

Lis les thermomètres suivants :

1)

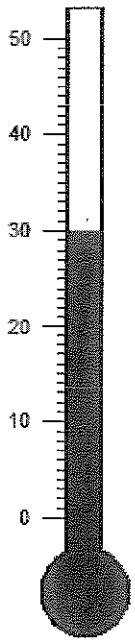

30 °C

2)

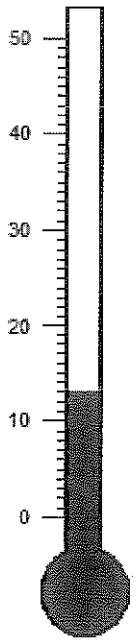

13 °C

3)

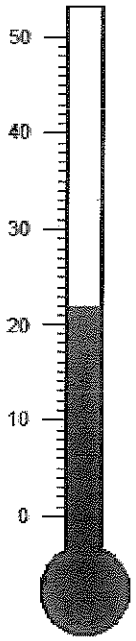

22 °C

4)

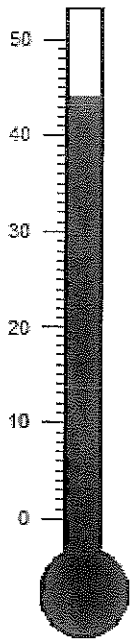

44 °C

5)

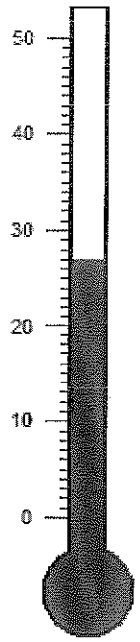

27 °C

6)

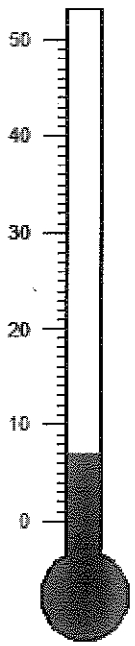

7 °C

7)

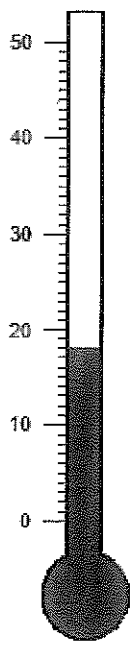

18 °C

8)

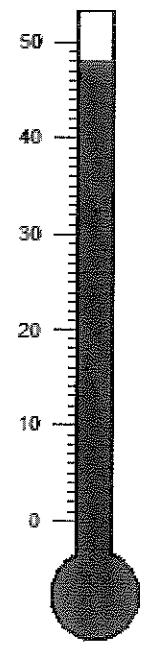

48 °C

9)

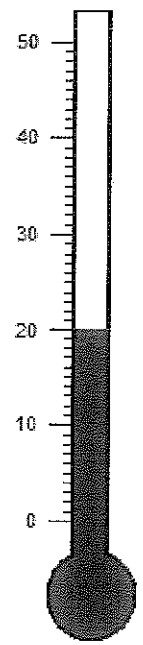

20 °C

10)

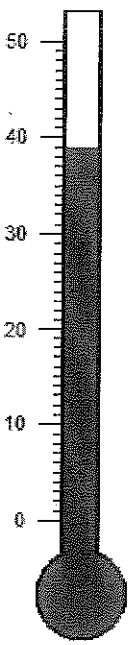

39 °C