Dessine les aiguilles.

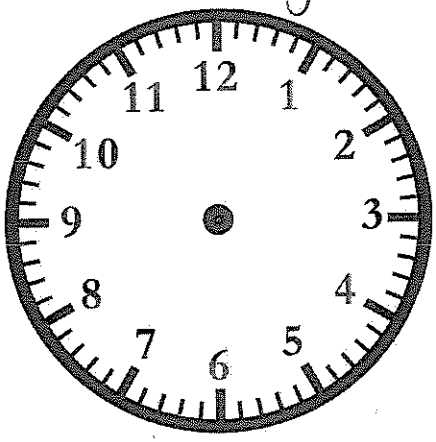

9h05

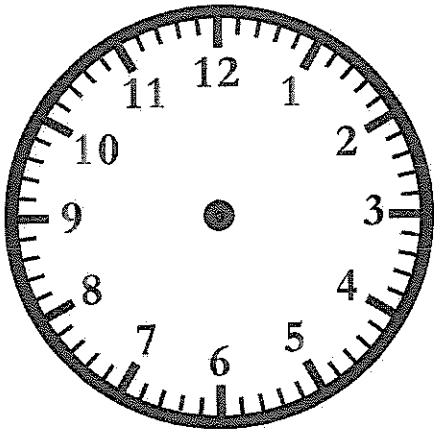

10h10

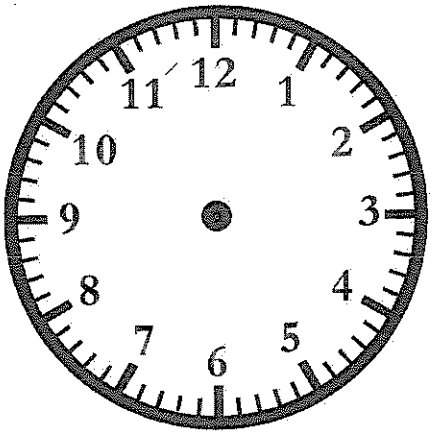

11h15

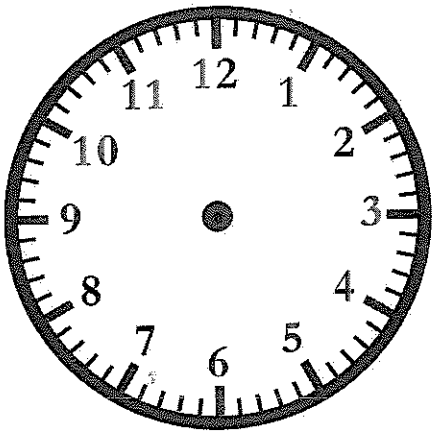

12h30

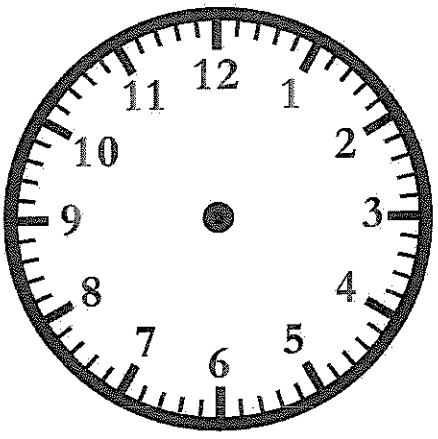

1h35

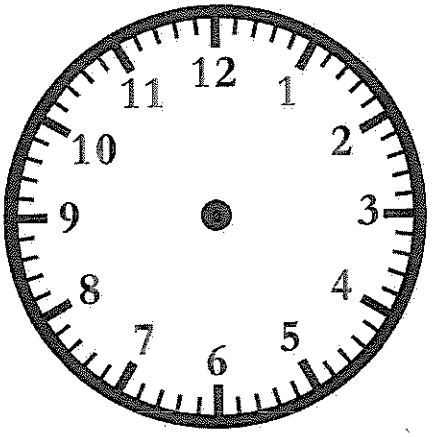

2h40

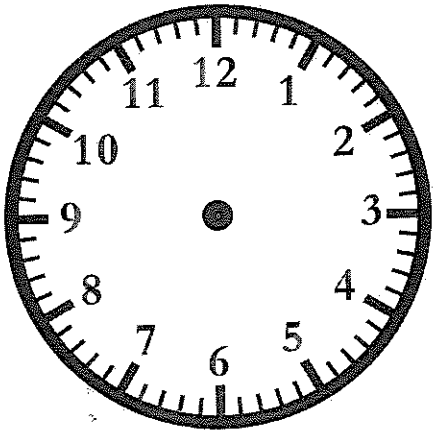

3h45

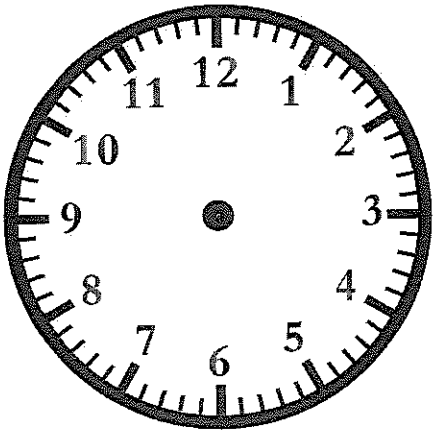

4h50

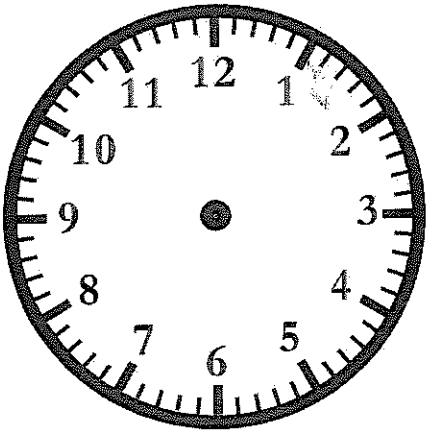

5h55

Lis les thermomètres suivants :

1)

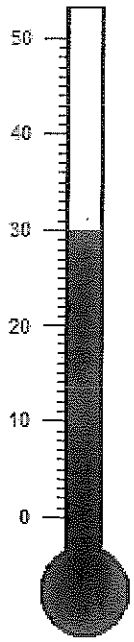

_____ °C

2)

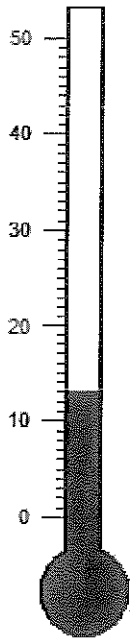

_____ °C

3)

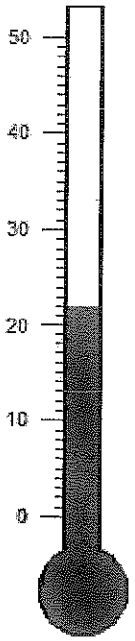

_____ °C

4)

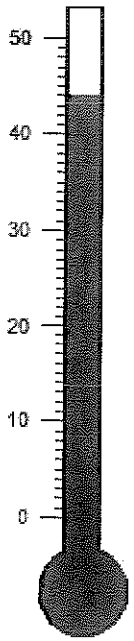

_____ °C

5)

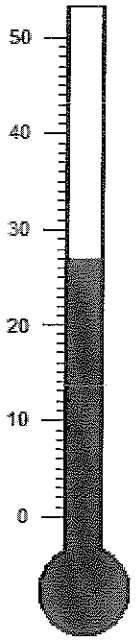

_____ °C

6)

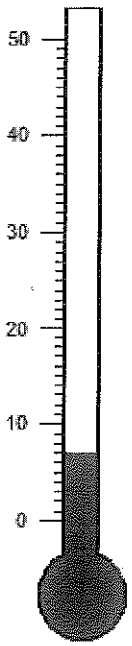

_____ °C

7)

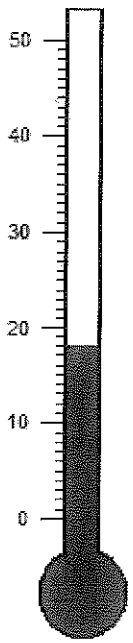

_____ °C

8)

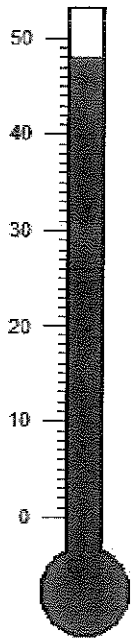

_____ °C

9)

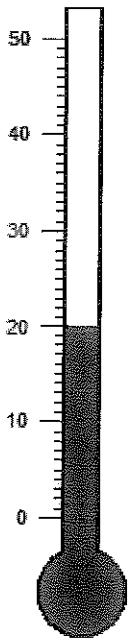

_____ °C

10)

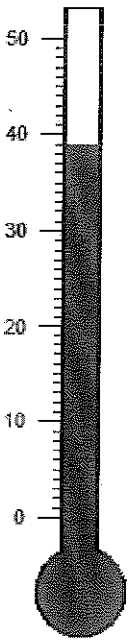

_____ °C