Prénom : ..... Date : .....

| MESURE | **Lire l'heure...** (02) |
|---|---|

- La petite aiguille indique **les heures (h)**.
- La grande aiguille indique **les minutes (min)**.

- **Dessine les deux aiguilles sur les horloges suivantes :**

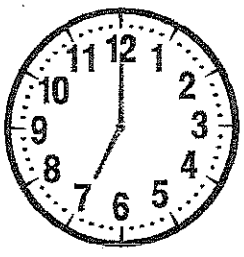

**7 h 00 min**

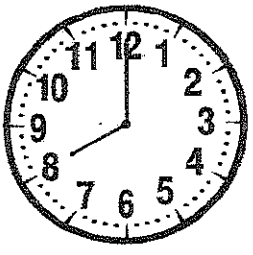

8 h 00 min

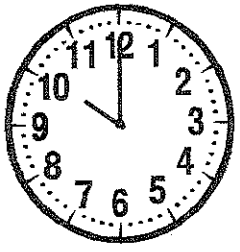

10 h 00 min

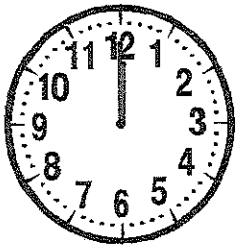

12 h 00 min

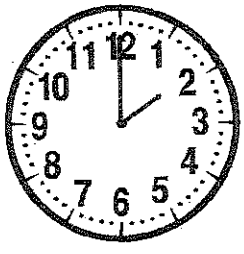

2 h 00 min

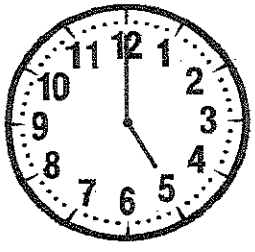

5 h 00 min

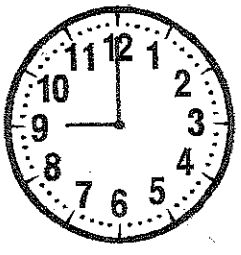

9 h 00 min

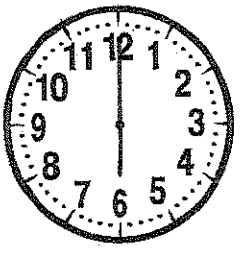

6 h 00 min

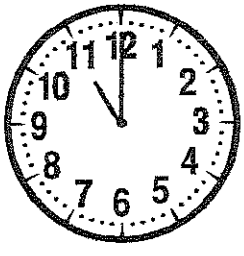

11 h 00 min

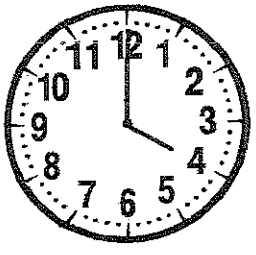

4 h 00 min

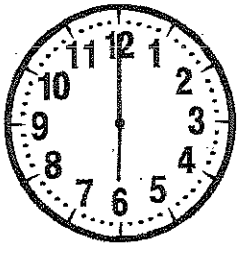

6h 00 min

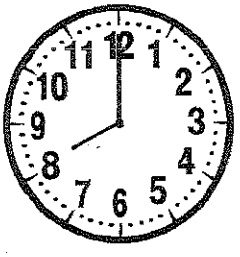

8h 00 min

- **Quelle heure est-il ?**

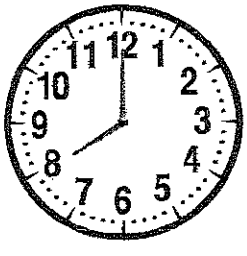

8h

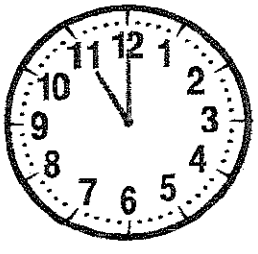

11h

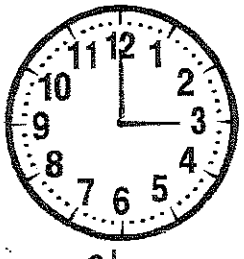

3h

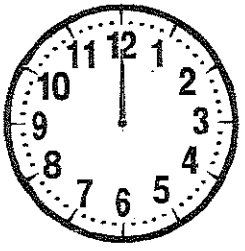

12h

Prénom : ..... Date : .....

MESURE

# Lire l'heure... (03)

- La petite aiguille indique **les heures (h)**.
- La grande aiguille indique **les minutes (min)**.

- **Quelle heure est-il ?**

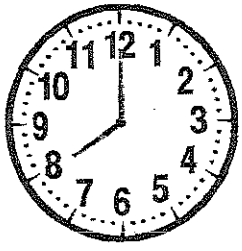
8h

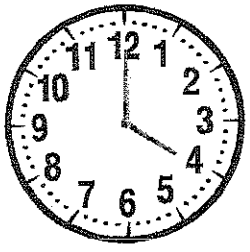
4h

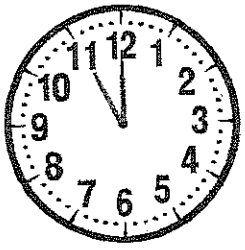
11h

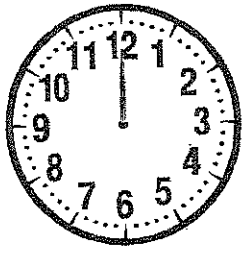
12h

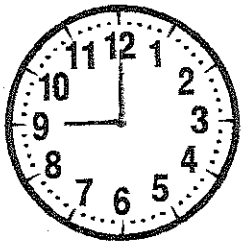
9h

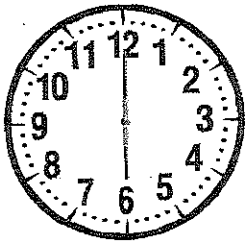
6h

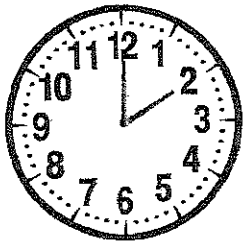
2h

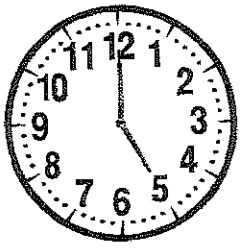
5h

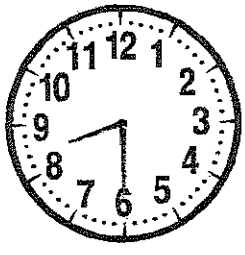
8h30

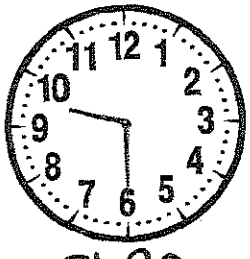
9h30

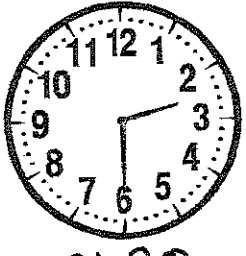
2h30

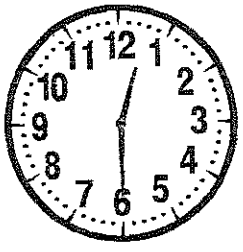
12h30

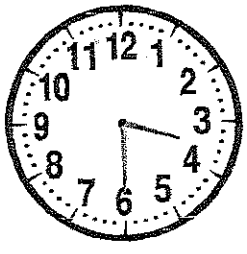
3h30

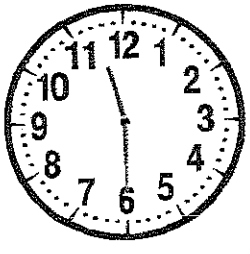
11h30

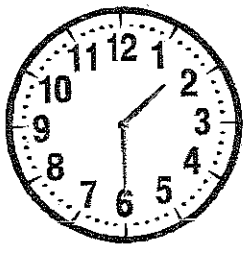
1h30

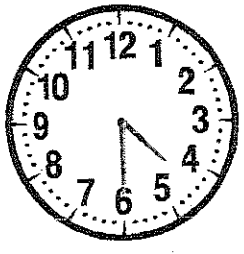
4h30

# Quelle heure est-il ?

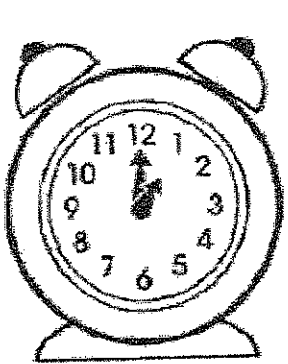

1h

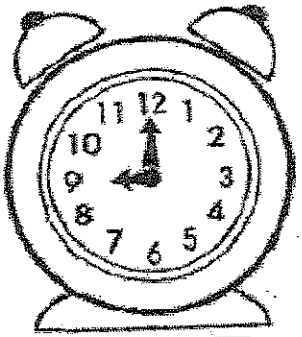

9h

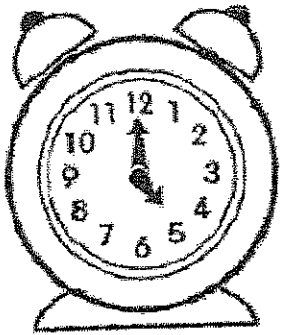

5h

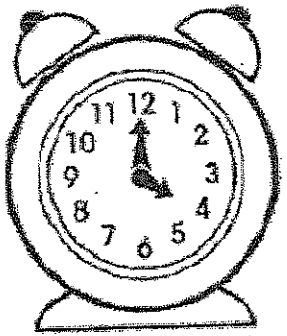

4h

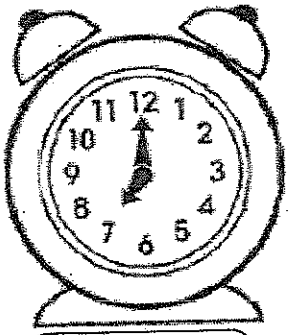

7h

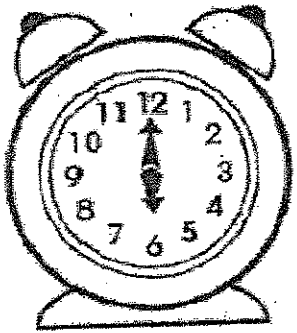

6h

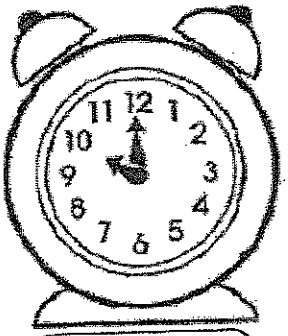

10h

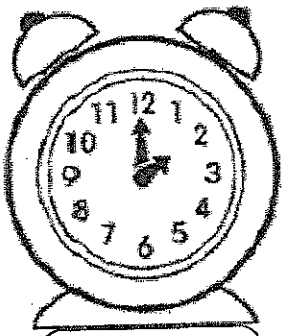

2h

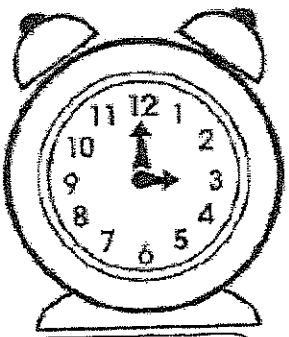

3h

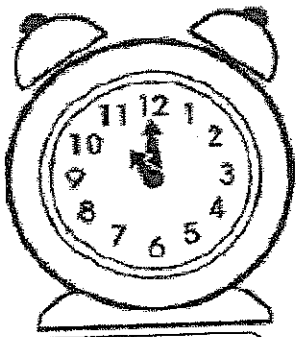

11h

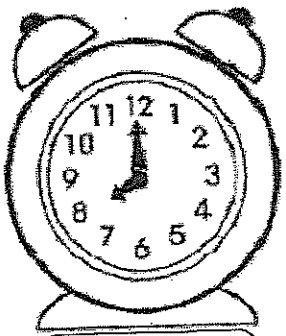

8h

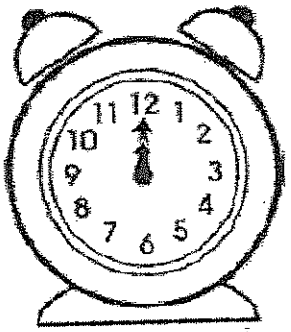

12h