Nom : _____ Date : _____

FICHE 4

Corrigé

Les solides

1 **Dessine le développement des solides donnés, puis écris leur nom.**

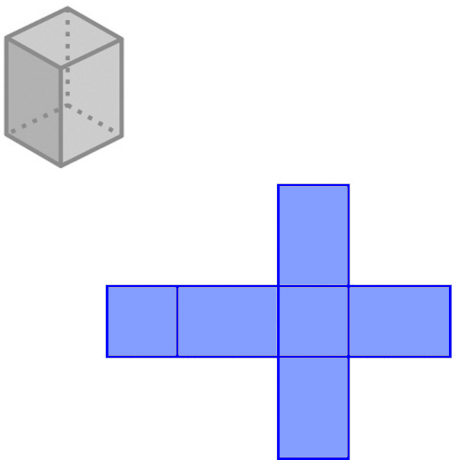

Un prisme à base carrée

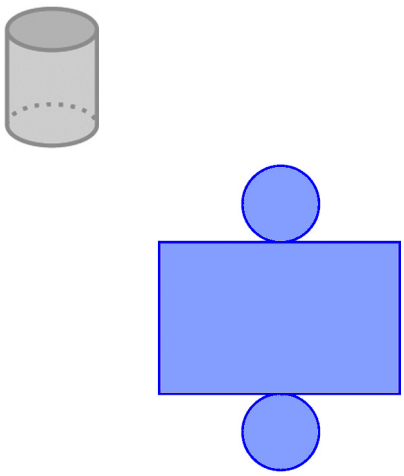

Un cylindre

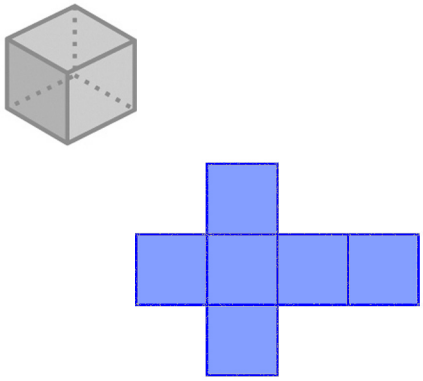

Un cube

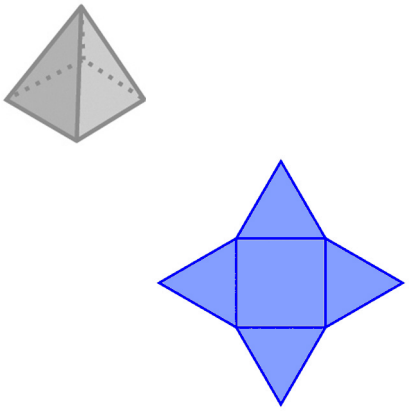

Une pyramide à base carrée

© ERPI Reproduction et modifications autorisées.